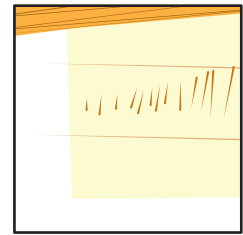




1.




2.



3.



4.



**DO CHYBAJÚCICH ŠTVORČEKOV NAPIŠ ČÍSLA SPRÁVNYCH DIELIKOV,  
ALEBO SI ICH VYSTRIHNI A NALEP NA SPRÁVNE MIESTO.**